FOOTBALL I SPY

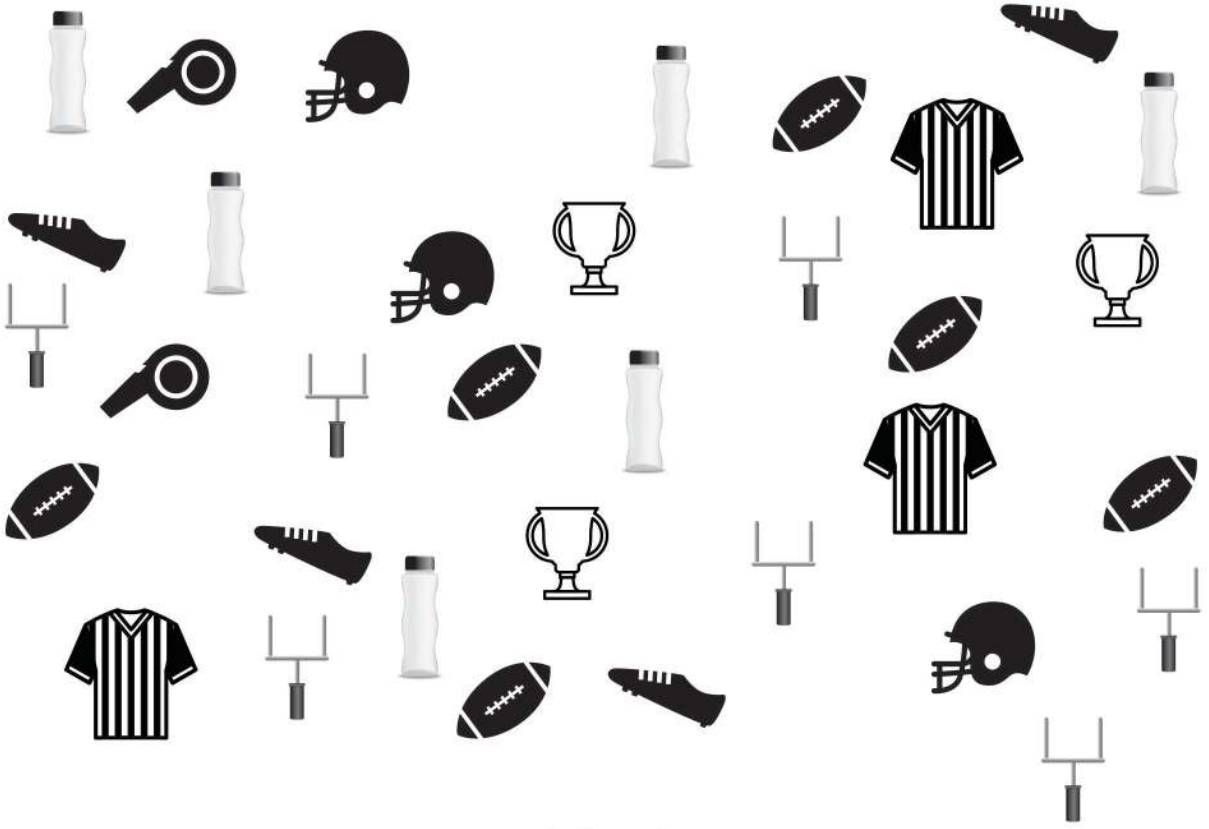

Find

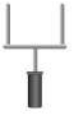 x _____

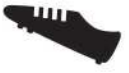 x _____

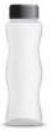 x _____

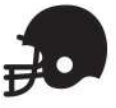 x _____

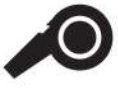 x _____

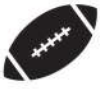 x _____

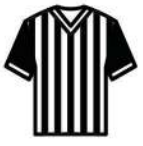 x _____

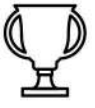 x _____

Cute Rascals®

Name:_____

Find tally and Graph

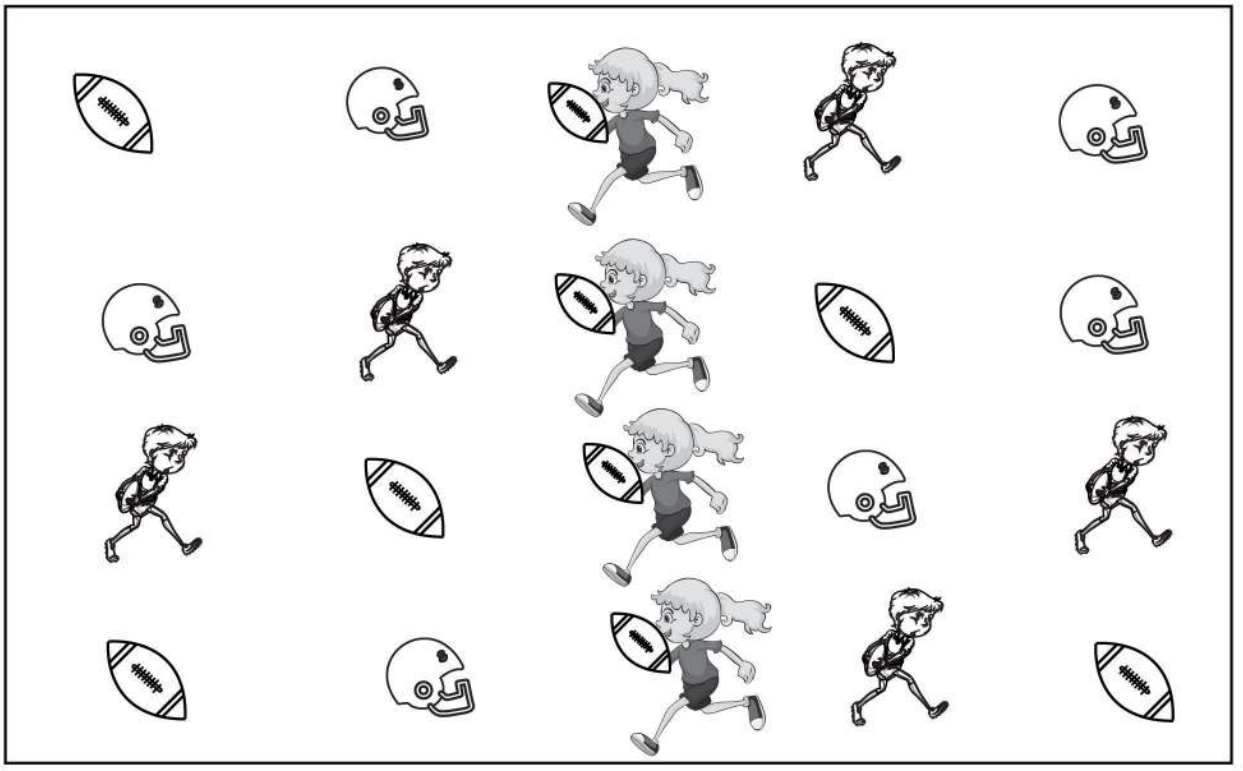

	Tally Chart

7			
6			
5			
4			
3			
2			
1			

Cute Rascals®